Name_____ **ECE 3510 Homework Bd2** Due: Thur, 4/4/24 d

1. Sketch the Bode plots for the following transfer functions. Label the graphs, give the slopes of the lines in the magnitude plot and draw the "smooth" lines.

   a)

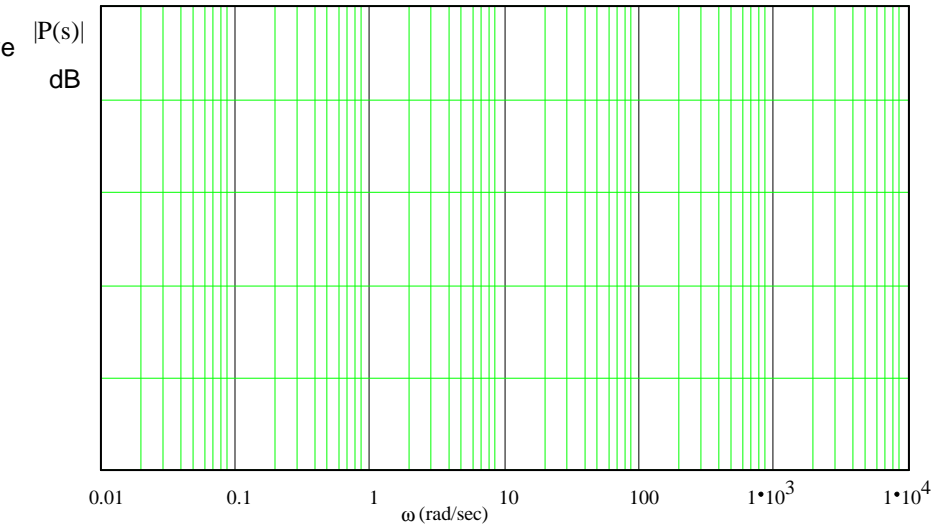

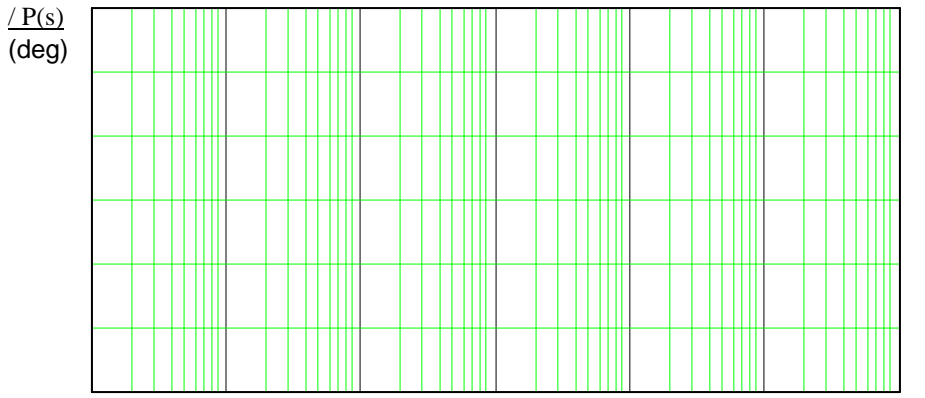

$P(s) = \dfrac{s + 50}{s^2 + 0.4 \cdot s + 4}$

   b)

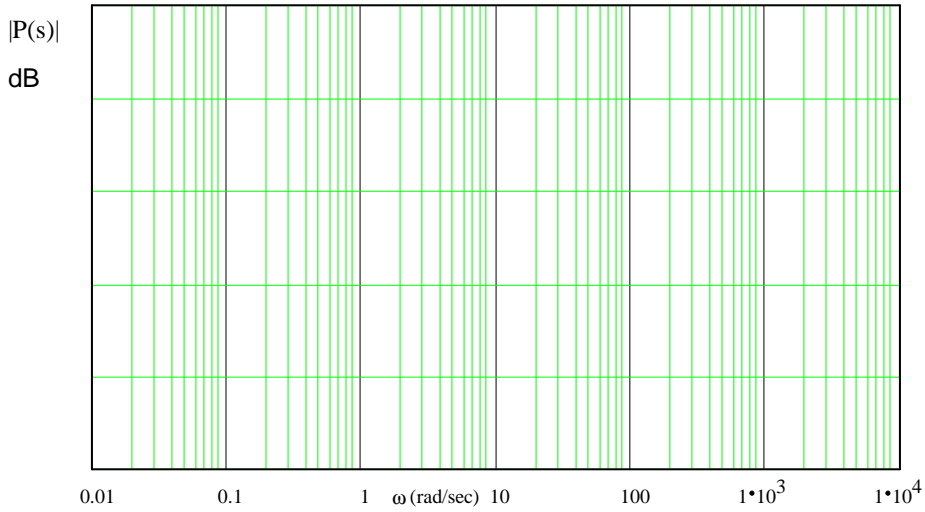

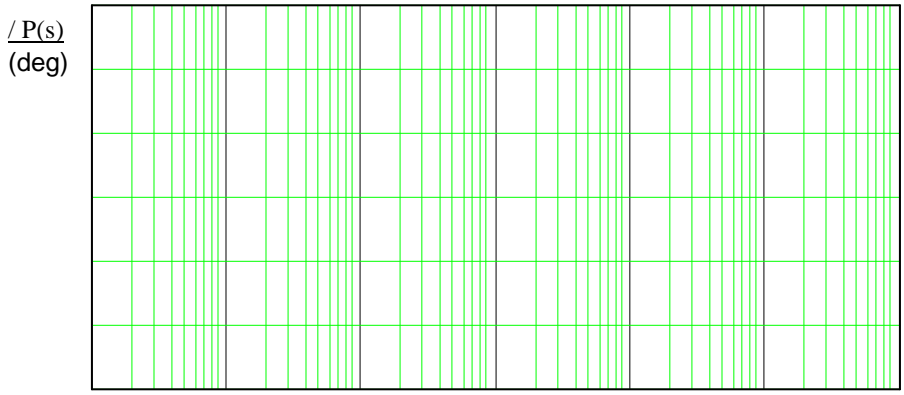

$P(s) = \dfrac{s^2 + 2 \cdot s + 100}{s^2}$ plot on next page

c)

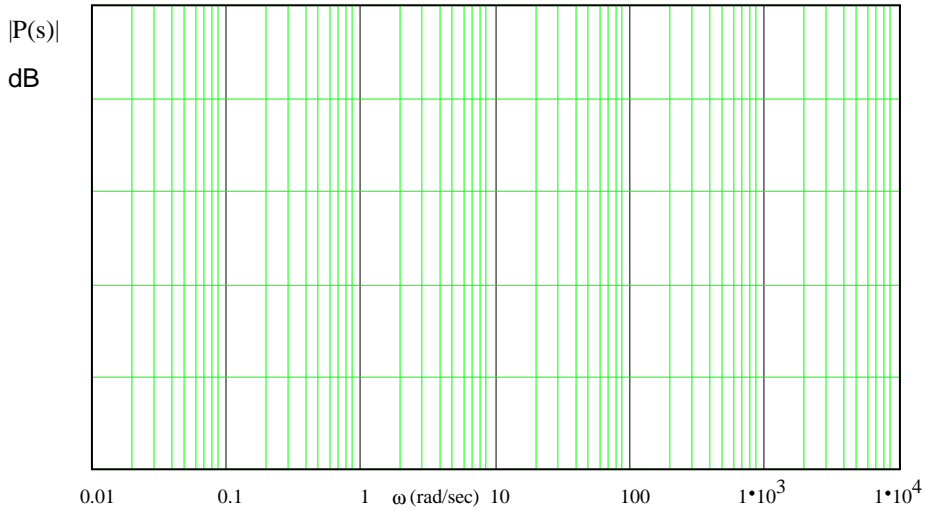

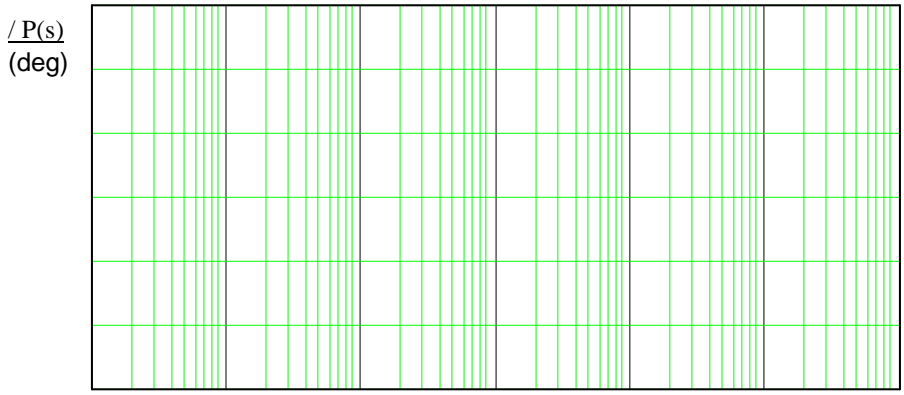

$P_2(s) := \dfrac{(s+4)\cdot(s+2000)}{s^2+2\cdot s+1600}$ plot below

1a)

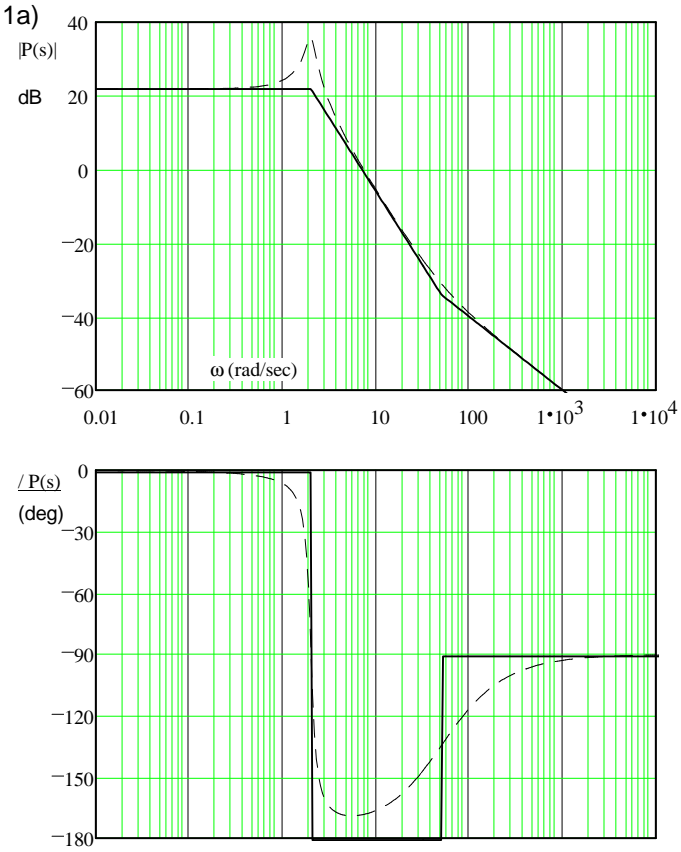
|P(s)|
dB
40
20
0
−20
−40
−60
ω (rad/sec)
0.01
0.1
1
10
100
1•10^3
1•10^4
/ P(s)
(deg)
0
−30
−60
−90
−120
−150
−180

b)

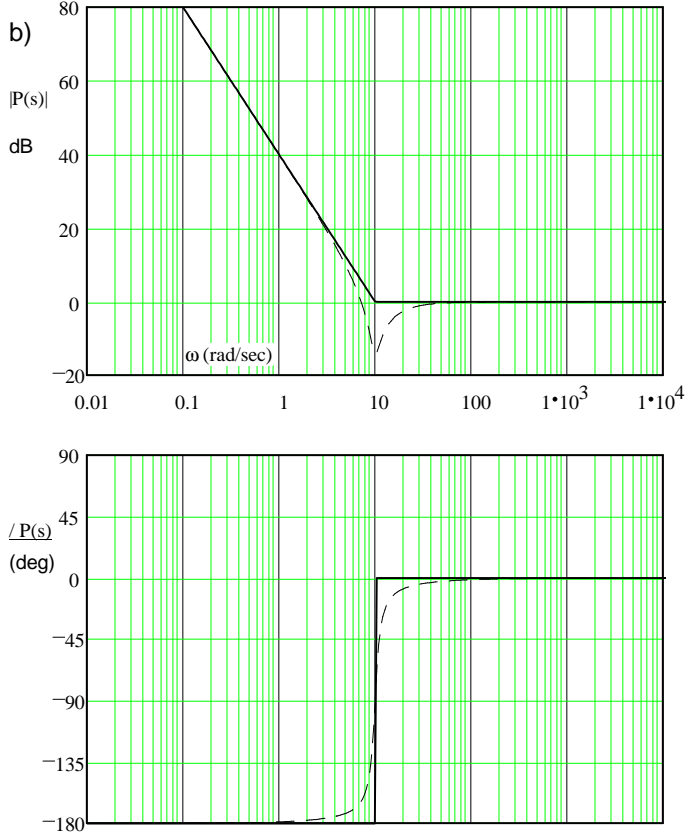
|P(s)|
dB
80
60
40
20
0
−20
ω (rad/sec)
0.01
0.1
1
10
100
1•10^3
1•10^4
/ P(s)
(deg)
90
45
0
−45
−90
−135
−180

c)

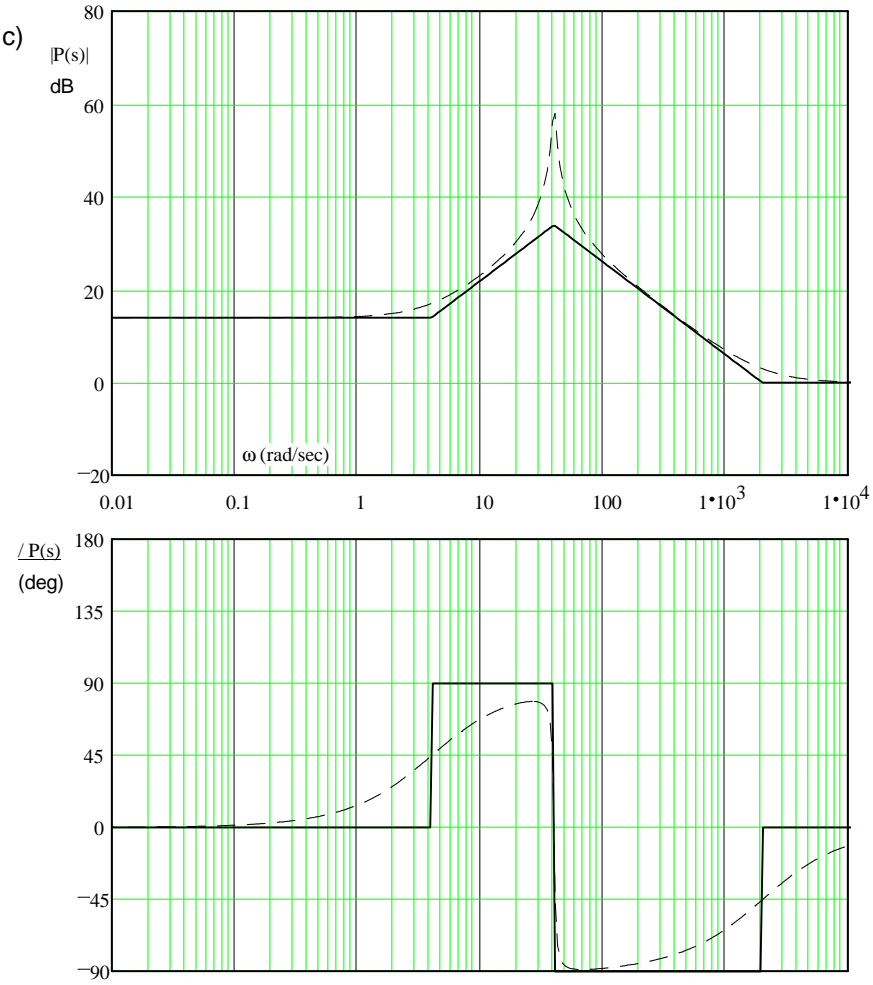
|P(s)|
dB
80
60
40
20
0
−20
ω (rad/sec)
0.01
0.1
1
10
100
1•10^3
1•10^4
/ P(s)
(deg)
180
135
90
45
0
−45
−90