Name: _____ ECE 2210 /00 homework DC1 Due: Sat, 8/24/24

a5

Scan your homework and convert to a pdf file. Turn in on Canvas. Homework is due by 11:59 p.m. on the due date.

The following problems are not meant to be hard. You should be able to do most of them in your head with no special formulas or calculations. In fact you should find them rather dumb and trivial. That's the point, I want to drill these concepts into your head so that you'll find them easy.

1.

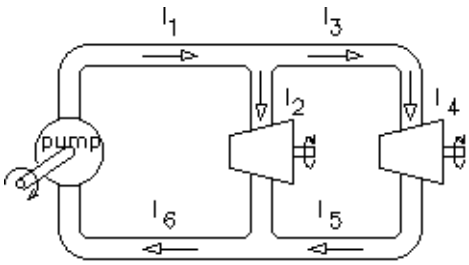

The figure at right shows a hydraulic system with a pump that converts rotational energy to fluid energy and two turbines which convert that energy back to rotational energy. Do NOT assume that the turbines are equal in size. This is a closed system containing an incompressible fluid with no places for that fluid to collect; i.e. flow in = flow out of any point or object. Kirchhoff's current law applies. The volumetric fluid flows are indicated by the arrows.

$I_1 := 0.01 \cdot \frac{m^3}{s}$ $I_2 := 0.007 \cdot \frac{m^3}{s}$

I_3 = _____ I_4 = _____ I_5 = _____ I_6 = _____

2.

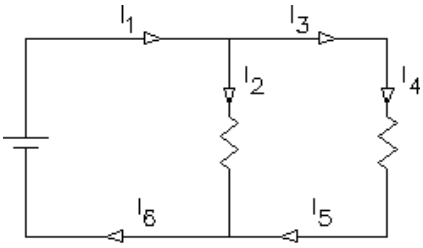

The figure at right shows an electrical circuit with a battery that converts chemical energy to electrical energy and two resistors which convert that electrical energy to heat energy. Do NOT assume that the resistors are equal in size. *All* electrical circuits are closed systems containing incompressible charges with no places for those charges to collect; i.e. flow in = flow out of any point or object. Kirchhoff's current law applies. . The electrical currents are indicated by the arrows.

$I_1 := 0.01 \cdot A$ $I_2 := 0.007 \cdot A$

I_3 = _____ I_4 = _____ I_5 = _____ I_6 = _____

3.

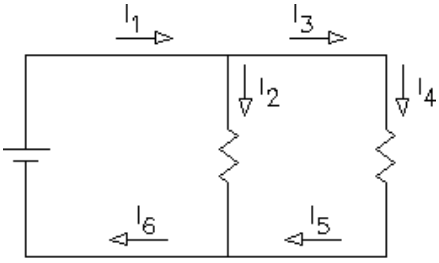

The figure at right shows a similar electrical circuit only now the electrical currents are indicated by the arrows next to the wires. This is a more common way to show the current flow because a little arrow in the wire is too easily confused with the electrical symbol for a diode. You'll learn about diodes later.

$I_2 := 20 \cdot mA$ $I_5 := 14 \cdot mA$

I_6 = _____ I_1 = _____ I_3 = _____ I_4 = _____

4.

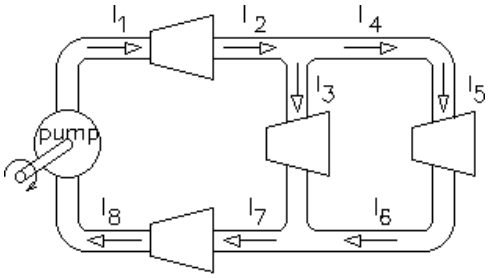

$I_3 := 0.004 \cdot \frac{m^3}{s}$ $I_5 := 0.001 \cdot \frac{m^3}{s}$ I_4 = _____

I_2 = _____ I_1 = _____ I_6 = _____

I_7 = _____ I_8 = _____

5.

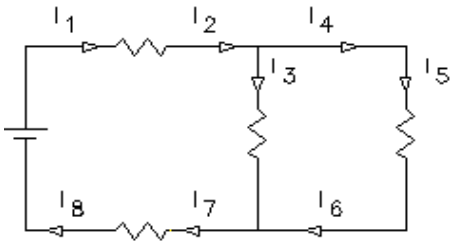

$I_3 := 4.5 \cdot mA$ $I_5 := 1.2 \cdot mA$ $I_4 =$ _____

$I_2 =$ _____ $I_1 =$ _____ $I_6 =$ _____

$I_7 =$ _____ $I_8 =$ _____

6.

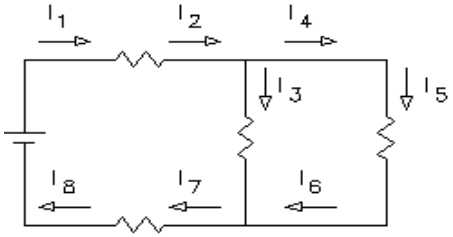

Again, a similar electrical circuit with the electrical current arrows in the more common position, next to the wires.

$I_6 := 0.03 \cdot A$ $I_7 := 0.08 \cdot A$ $I_8 =$ _____

$I_1 =$ _____ $I_2 =$ _____ $I_3 =$ _____

$I_4 =$ _____ $I_5 =$ _____

7.

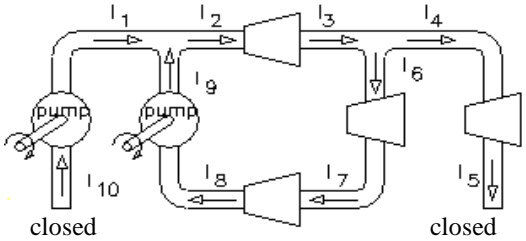

$I_9 := 0.04 \cdot \frac{m^3}{s}$ $I_1 =$ _____ $I_2 =$ _____

$I_3 =$ _____ $I_4 =$ _____ $I_5 =$ _____

$I_6 =$ _____ $I_7 =$ _____ $I_8 =$ _____ $I_7 =$ _____ $I_{10} =$ _____

8.

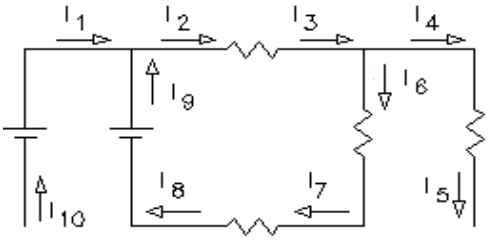

$I_9 := 0.06 \cdot A$ $I_1 =$ _____ $I_2 =$ _____

$I_3 =$ _____ $I_4 =$ _____ $I_5 =$ _____

$I_6 =$ _____ $I_7 =$ _____ $I_8 =$ _____ $I_7 =$ _____ $I_{10} =$ _____

9.

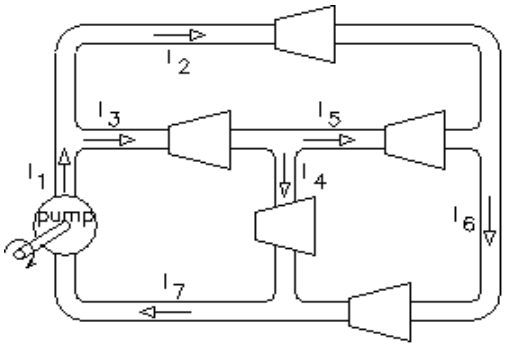

$I_4 := 0.05 \cdot \frac{m^3}{s}$ $I_5 := 0.014 \cdot \frac{m^3}{s}$ $I_6 := 0.03 \cdot \frac{m^3}{s}$

$I_1 =$ _____ $I_2 =$ _____

$I_3 =$ _____ $I_7 =$ _____

10.

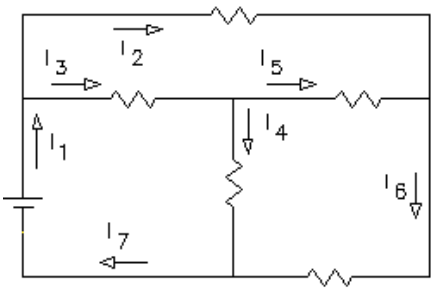

$I_4 := 20 \cdot mA$ $I_5 := 10 \cdot mA$ $I_6 := 22 \cdot mA$

I_1 = _____ I_2 = _____

I_3 = _____ I_7 = _____

11.

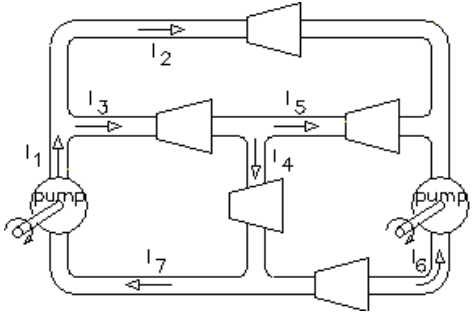

Careful here, there are now two pumps. Also, given the flow arrows shown, one or more of the flows must come out **negative**.

$I_2 := 0.005 \cdot \frac{m^3}{s}$ $I_6 := 0.03 \cdot \frac{m^3}{s}$ $I_7 := 0.015 \cdot \frac{m^3}{s}$

I_1 = _____ I_3 = _____

I_4 = _____ I_5 = _____

12. What does a negative fluid flow physically mean?

13.

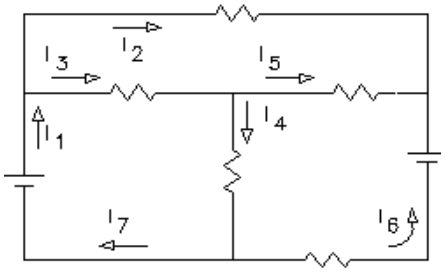

$I_1 := 0.01 \cdot A$ $I_5 := -20 \cdot mA$ $I_6 := 35 \cdot mA$

I_2 = _____ I_3 = _____

I_4 = _____ I_7 = _____

14. What does a negative electrical current physically mean?

15.

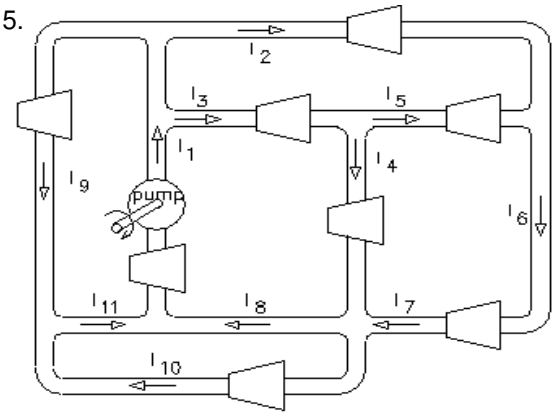

$I_4 := 0.05 \cdot \frac{m^3}{s}$ $I_5 := 0.03 \cdot \frac{m^3}{s}$ $I_7 := 0.045 \cdot \frac{m^3}{s}$

$I_9 := 0.06 \cdot \frac{m^3}{s}$ I_1 = _____

I_2 = _____ I_3 = _____

I_6 = _____ I_8 = _____

I_{10} = _____ I_{11} = _____

16.

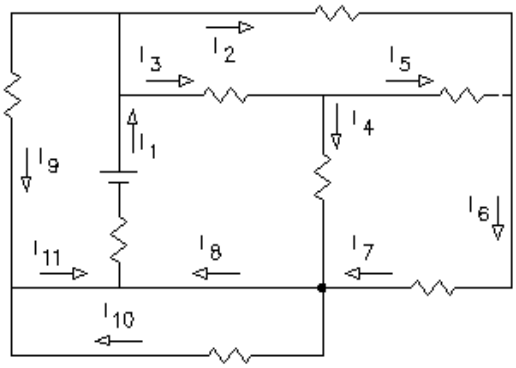

$I_1 := 100 \cdot mA$ $I_2 := 50 \cdot mA$ $I_3 := 30 \cdot mA$

$I_6 := 66 \cdot mA$ I_4 = _____

I_5 = _____ I_7 = _____

I_8 = _____ I_9 = _____

I_{10} = _____ I_{11} = _____

17.

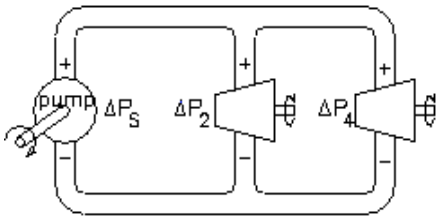

The figure at right shows the pressure differentials across elements in a hydraulic system. The side indicated by the + sign is the higher pressure side. Conversely, - indicates the lower pressure. ΔP_S is the pressure difference supplied by the pump (S for **S**ource). ΔP_2 is the pressure difference driving the left turbine and ΔP_4 is the pressure difference driving the right turbine. Assume no pressure losses or discontinuities in the pipes, joints, or corners; i.e. all connected pipes are at exactly the same pressure. Finally, the fluid has no mass, so gravity and Bernoulli can go take a hike.

$\Delta P_S := 12 \cdot \frac{N}{m^2} = 12 \cdot Pa$ ΔP_2 = _____ ΔP_4 = _____

Yes, I know that these are ridiculously low pressures for a hydraulic system.

18.

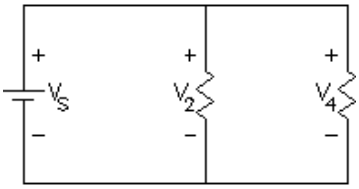

The figure at right shows the voltage differentials across elements in an electrical circuit. The side indicated by the + sign is the higher voltage side. Conversely, - indicates the lower voltage. V_S is the voltage supplied by the battery. V_2 is the voltage across the left resistor and V_4 is the voltage across the right resistor. You may assume no voltage drops across any of the wires or connections in practically *all* electrical schematics; i.e. all connected wires are at exactly the same voltage (electrical potential).

$V_S := 12 \cdot V$ (V = volts) V_2 = _____ V_4 = _____

19.

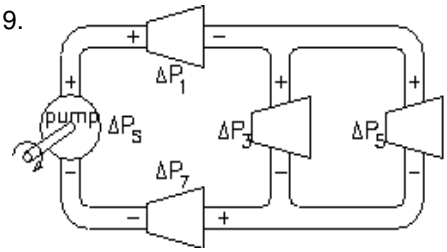

$\Delta P_S := 400 \cdot kPa$ $\Delta P_1 := 180 \cdot kPa$ $\Delta P_3 := 100 \cdot kPa$

ΔP_5 = _____ ΔP_7 = _____

20.

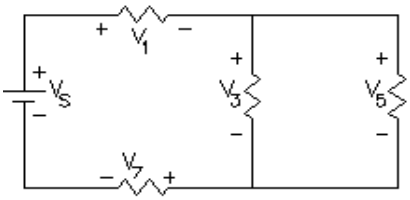

$V_1 := 10 \cdot V$ $V_5 := 3 \cdot V$ $V_7 := 2 \cdot V$

V_S = _____ V_3 = _____

ECE 2210 / 00 homework DC1 p5

21.

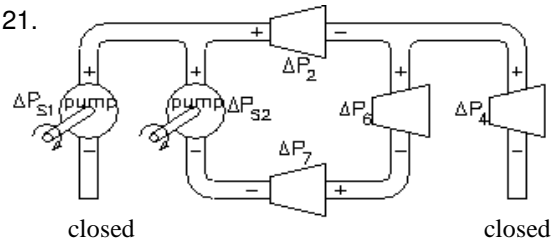

$\Delta P_{S1} := 200 \cdot kPa$ $\Delta P_{S2} := 150 \cdot kPa$ $\Delta P_2 := 50 \cdot kPa$ $\Delta P_6 := 60 \cdot kPa$

ΔP_4 = _____ ΔP_7 = _____

22.

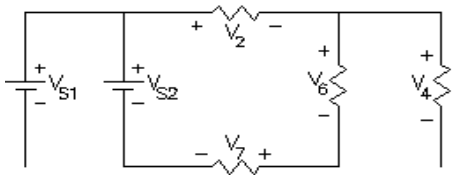

$V_{S1} := 6 \cdot V$ $V_2 := 2 \cdot V$ $V_6 := 2.4 \cdot V$ $V_7 := 3.2 \cdot V$

V_{S2} = _____ V_4 = _____

23.

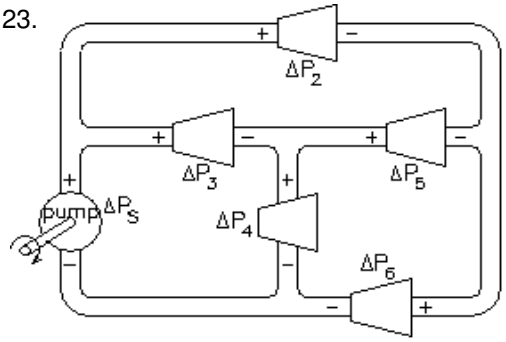

$\Delta P_3 := 120 \cdot kPa$ $\Delta P_4 := 80 \cdot kPa$ $\Delta P_6 := 110 \cdot kPa$

ΔP_S = _____ ΔP_2 = _____

ΔP_5 = _____

24. What does a negative pressure difference physically mean?

25.

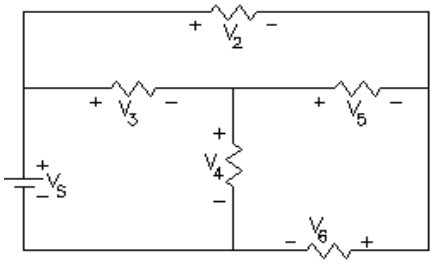

$V_3 := 2.3 \cdot V$ $V_5 := 0.5 \cdot V$ $V_6 := 3.2 \cdot V$

V_S = _____ V_2 = _____

V_4 = _____

26.

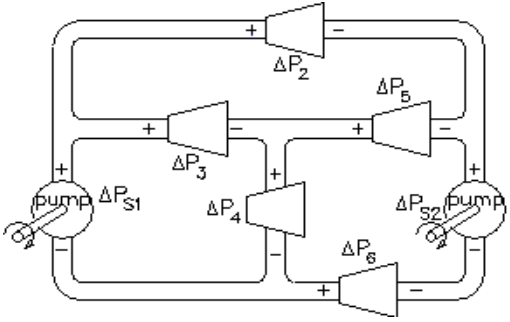

Watch your + and - signs very carefully now.

$\Delta P_2 := 140 \cdot kPa$ $\Delta P_3 := 230 \cdot kPa$ $\Delta P_4 := 50 \cdot kPa$ $\Delta P_6 := 210 \cdot kPa$

ΔP_{S1} = _____ ΔP_{S2} = _____

ΔP_5 = _____

27.

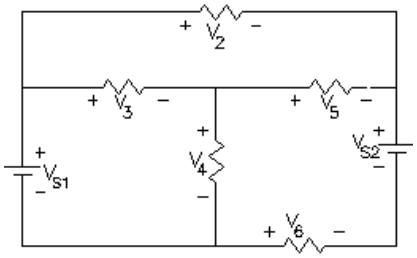

$V_{S1} := 14 \cdot V$ $V_{S2} := 3 \cdot V$ $V_2 := 6 \cdot V$ $V_3 := 4 \cdot V$

V_4 = _____ V_5 = _____

V_6 = _____

Think about the current through the 2nd battery. What is happening to that battery?

28.

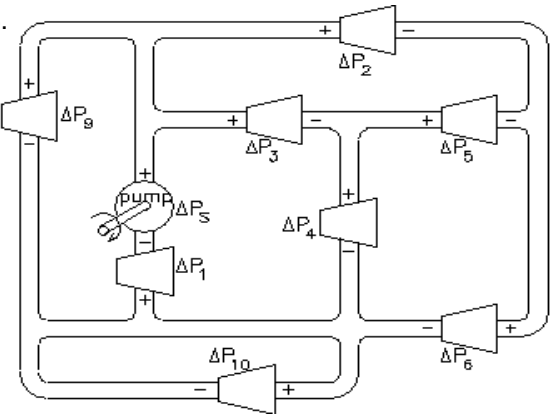

$\Delta P_1 := 200 \cdot kPa$ $\Delta P_2 := 1100 \cdot kPa$

$\Delta P_3 := 600 \cdot kPa$ $\Delta P_9 := 1800 \cdot kPa$

$\Delta P_S =$ _____ $\Delta P_4 =$ _____

$\Delta P_5 =$ _____ $\Delta P_6 =$ _____

$\Delta P_{10} =$ _____

29.

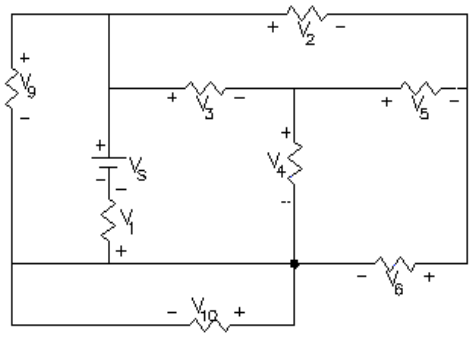

$V_S := 18 \cdot V$ $V_3 := 6 \cdot V$ $V_4 := 8 \cdot V$ $V_5 := 2 \cdot V$

$V_1 =$ _____ $V_2 =$ _____

$V_6 =$ _____ $V_9 =$ _____

$V_{10} =$ _____

Answers

1. $I_3 = I_4 = I_5 := 0.003 \cdot \frac{m^3}{s}$, $I_6 := 0.01 \cdot \frac{m^3}{s}$

2. $I_3 = I_4 = I_5 := 0.003 \cdot A$, $I_6 := 0.01 \cdot A$

3. $I_6 = I_1 := 34 \cdot mA$, $I_3 = I_4 := 14 \cdot mA$

4. $I_4 = I_6 := 0.001 \cdot \frac{m^3}{s}$, $I_1 = I_2 = I_7 = I_8 := 0.005 \cdot \frac{m^3}{s}$

5. $I_4 = I_6 := 1.2 \cdot mA$, $I_1 = I_2 = I_7 = I_8 := 5.7 \cdot mA$

6. $I_1 = I_2 = I_8 := 80 \cdot mA$, $I_3 := 50 \cdot mA$, $I_4 = I_5 := 30 \cdot mA$

7. $I_1 = I_{10} = I_4 = I_5 := 0 \cdot \frac{m^3}{s}$, $I_2 = I_3 = I_7 = I_8 := 0.04 \cdot \frac{m^3}{s}$

8. $I_1 = I_{10} = I_4 = I_5 := 0 \cdot A$,
$I_2 = I_3 = I_7 = I_8 := 0.06 \cdot A$

9. $I_1 = I_7 := 0.080 \cdot \frac{m^3}{s}$, $I_2 := 0.016 \cdot \frac{m^3}{s}$, $I_3 := 0.064 \cdot \frac{m^3}{s}$

10. $I_1 = I_7 := 42 \cdot mA$, $I_2 := 12 \cdot mA$, $I_3 := 30 \cdot mA$

11. $I_1 := 0.015 \cdot \frac{m^3}{s}$, $I_3 := 0.010 \cdot \frac{m^3}{s}$, $I_4 := 0.045 \cdot \frac{m^3}{s}$, $I_5 := -0.035 \cdot \frac{m^3}{s}$

12. Actual flow is in direction opposite to the arrow direction.

13. $I_2 := -15 \cdot mA$, $I_3 := 25 \cdot mA$, $I_4 := 45 \cdot mA$, $I_7 := 10 \cdot mA$

14. "

15. $I_1 := 0.155 \cdot \frac{m^3}{s}$, $I_2 := 0.015 \cdot \frac{m^3}{s}$, $I_3 := 0.080 \cdot \frac{m^3}{s}$, $I_6 := 0.045 \cdot \frac{m^3}{s}$, $I_8 := 0.095 \cdot \frac{m^3}{s}$, $I_{10} := 0 \cdot \frac{m^3}{s}$, $I_{11} := 0.060 \cdot \frac{m^3}{s}$

16. $I_4 := 14 \cdot mA$, $I_5 := 16 \cdot mA$, $I_7 := 66 \cdot mA$, $I_8 := 80 \cdot mA$, $I_9 := 20 \cdot mA$, $I_{10} := 0 \cdot mA$, $I_{11} := 20 \cdot mA$

17. $\Delta P_2 = \Delta P_4 := 12 \cdot Pa$

18. $V_2 = V_4 := 12 \cdot V$

19. $\Delta P_5 := 100 \cdot kPa$, $\Delta P_7 := 120 \cdot kPa$

20. $V_S := 15 \cdot V$, $V_3 := 3 \cdot V$

21. $\Delta P_4 := 0 \cdot kPa$, $\Delta P_7 := 40 \cdot kPa$

22. $V_{S2} := 7.6 \cdot V$, $V_4 := 0 \cdot V$

23. $\Delta P_S := 200 \cdot kPa$, $\Delta P_2 := 90 \cdot kPa$, $\Delta P_5 := -30 \cdot kPa$

24. The actual + & - should be reversed from those on drawing

25. $V_S := 6 \cdot V$, $V_2 := 2.8 \cdot V$, $V_4 := 3.7 \cdot V$

26. $\Delta P_{S1} := 280 \cdot kPa$, $\Delta P_{S2} := 350 \cdot kPa$, $\Delta P_5 := -90 \cdot kPa$

27. $V_4 := 10 \cdot V$, $V_5 := 2 \cdot V$, $V_6 := -5 \cdot V$ battery is charging

28. $\Delta P_S := 2000 \cdot kPa$, $\Delta P_4 := 1200 \cdot kPa$, $\Delta P_5 := 500 \cdot kPa$,
$\Delta P_6 := 700 \cdot kPa$, $\Delta P_{10} := 0 \cdot kPa$

29. $V_1 := 4 \cdot V$, $V_2 := 8 \cdot V$, $V_6 := 6 \cdot V$, $V_9 := 14 \cdot V$, $V_{10} := 0 \cdot V$